Arc Length and Surface Area

Learning Goals

- Setup and evaluate an x or a y integral for the length of a given curve
- Setup and evaluate an x or a y integral for a surface of revolution about the x or the y-axis

Contents

1 Arc Length **2**

2 Surface Area **6**

3 More Examples **9**

4 Gabriel's Horn Example **11**

1 Arc Length

How can we approximate the length of a curve? How did we find the area of a region?

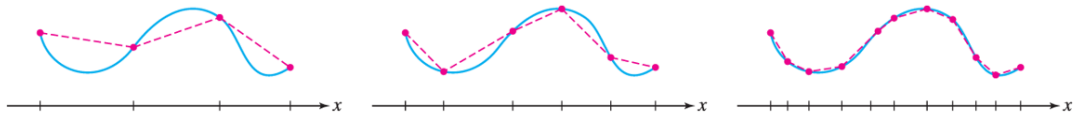

We want to do the same thing for length: Break it up into little pieces that we know how to compute and add them up, resulting in an integral.

Rogawski et al., *Calculus: Early Transcendentals*, 4e, © 2019 W. H. Freeman and Company

Each of these parts are straight lines. If this is the graph of $f(x)$, then we can find the length of each of these segments.

Formula for Arc Length

Assume that f' exists and is continuous on $[a.b]$. Then the arc length s of $y = f(x)$ over $[a, b]$ is equal to

Example: Find the length of the curve $y = x^{3/2}$ over the interval $[2, 5]$.

2 Surface Area

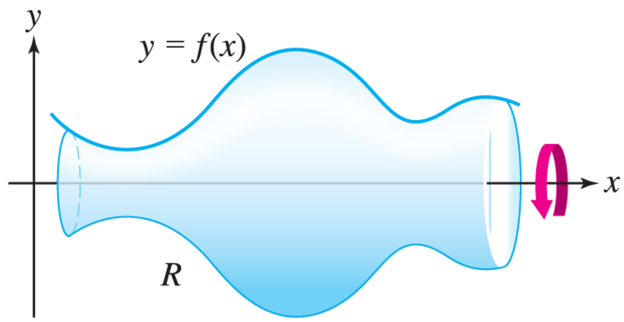

Another way we can use this idea is in computing the surface area of solids of revolution. Consider a curve $f(x)$ that we want to rotate around the x-axis.

Rogawski et al., *Calculus: Early Transcendentals*, 4e, © 2019 W. H. Freeman and Company

How would we compute the volume?

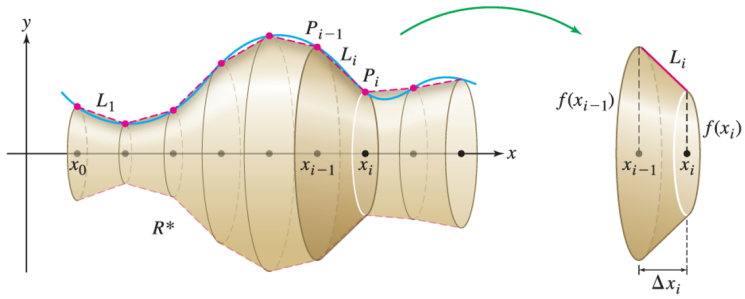

How can we use this idea for surface area?

Rogawski et al., *Calculus: Early Transcendentals*, 4e, © 2019 W. H. Freeman and Company

Area of a Surface of Revolution: Assume that $f(x) \geq 0$ and that f' exists and is continuous on the interval $[a, b]$. The surface area S of the surface obtained by rotatin the graph of f around the x-axis for $a \leq x \leq b$ is equal to

Example: Find the surface area of the surface of revolution created by revolving the graph of $y = e^{-x}$ over the interval $[2, 4]$ around the x-axis.

3 More Examples

Example: Find the length of the curve $y = \frac{1}{4}x^2 - \frac{1}{2}\ln x$ over the interval $[1, 4e]$

Example: Find the arc-length of the curve $y = \frac{1}{x}$ on the interval $[2, 4]$

4 Gabriel's Horn Example

Example: Gabriel's Horn. Consider the surface generated by rotating the graph of $y = \frac{1}{x}$ on $[1, \infty)$ around the x-axis. Find the volume of this surface of revolution and its surface area.